ST. LAWRENCE HIGH SCHOOL
A JESUIT CHRISTIAN MINORITY INSTITUTION
27, BALLYGUNGE CIRCULAR ROAD. KOLKATA -700019
Worksheet Number- 23

Subject :Arithmetic **Second Term** **Class:II** **Date: 18-06 -2020**

Topic : **Shapes and Patterns & Mental Maths**

I. Name the following shapes:

1)

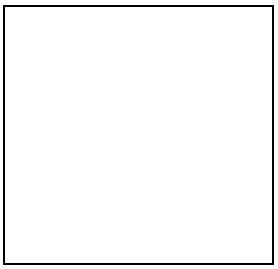

Answer:

2)

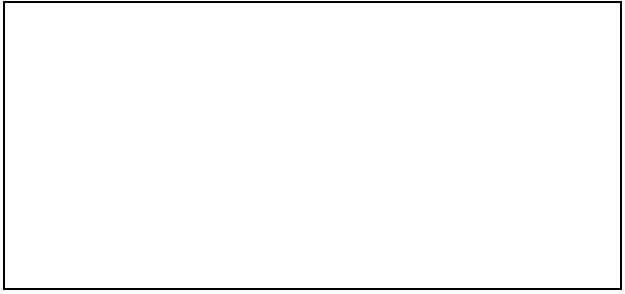

Answer:

3)

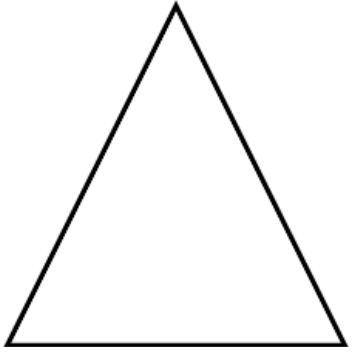

Answer:

4)

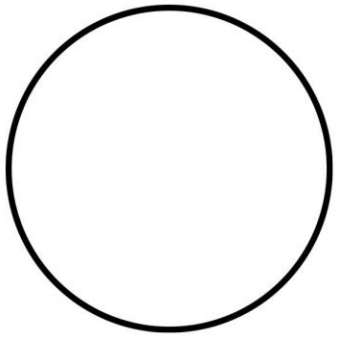

Answer:

---

5)

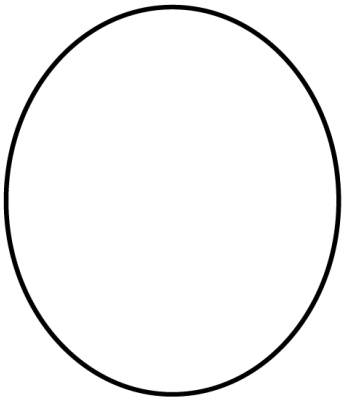

Answer:

---

6)

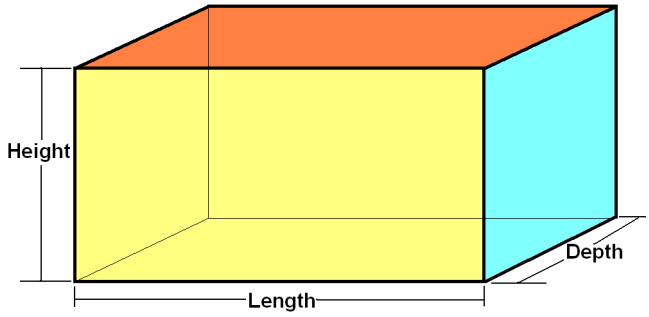

Answer:

---

7)

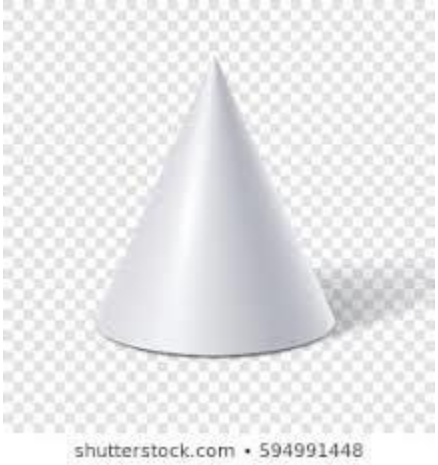

Answer:

---

8)

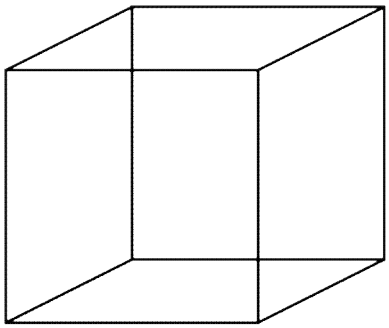

Answer:

---

9)

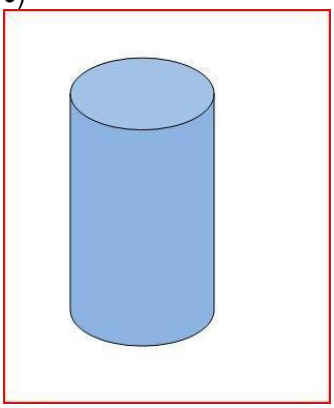

Answer:

---

10)

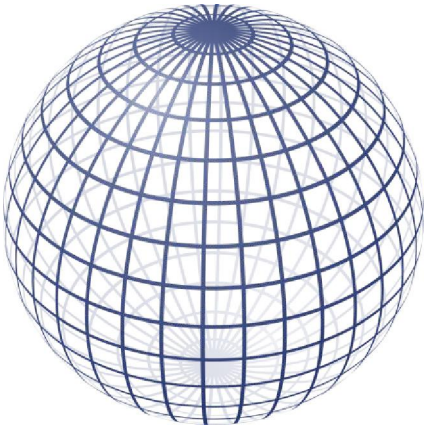

Answer:

II. Do as directed.

1. 25 + 175 = ____ tens
2. 7 hundreds + 5 tens = ____
3. 75 - ___ = 50
4. Add 6 to 6 hundreds. ____
5. 150 + 150 + 3 tens = ____
6. 80 – (8 + 2) = ___
7. 145 + 8 = ___ tens + ___ ones
8. ____is 1 more than 699.
9. Take away 6 from 21. ____
10. How many 10s are there in 360? ___

Ms. Donna Kanikam.