ST. LAWRENCE HIGH SCHOOL
A JESUIT CHRISTIAN MINORITY INSTITUTION
27, BALLYGUNGE CIRCULAR ROAD. KOLKATA -700019
Answer-Worksheet Number- 31

Subject :Arithmetic Second Term Class: II Date: 28-06 -2020

TIME

I. Fill in the blanks.

1) There are 60 minutes in an hour.

2) There are 60 seconds in a minute.

3) The minute hand takes 5 minutes to move from one number to the next.

4) In one hour the minute hand completes one round on the clock face.

5) The hour hand takes one hour to move from one number to the next.

6) There are 7 days in a week.

II. Tell the time.

1) The hour hand is at 5 and minute hand is at 12 – 5: 00 or 5 o' clock
2) The hour hand is at 7 and minute hand is at 12 – 7: 00 or 7 o' clock
3) The hour hand is at 8 and minute hand is at 12 – 8: 00 or 8 o' clock
4) The hour hand between 9 and 10 and minute hand at 6 – 9: 30 or half past 9
5) The hour hand between 2 and 3 and minute hand at 6 – 2: 30 or half past 2

III. Write the time shown in the figures below.

1)

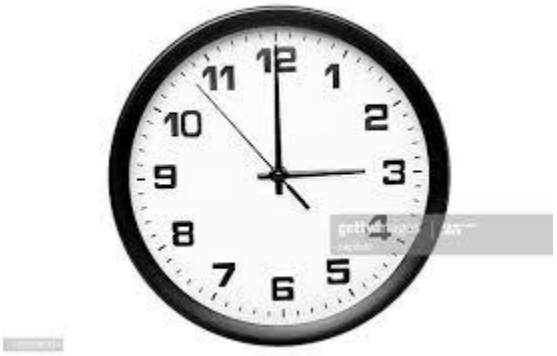

Answer: - 3: 00 or 3 o'clock

2)

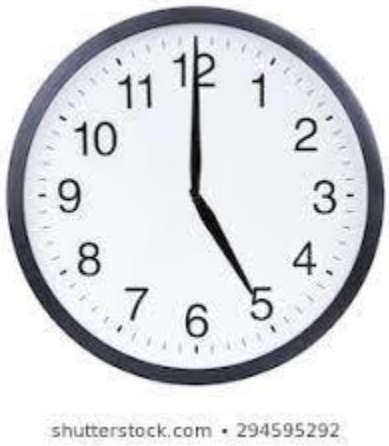

Answer: - 5: 00 or 5 o'clock

3)

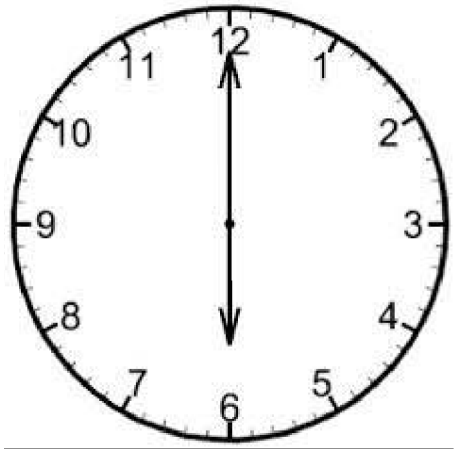

Answer: - 4: 00 or 4 o'clock

4)

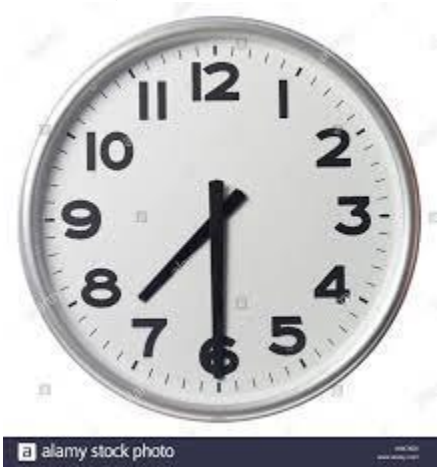

Answer: - 7: 30 or half past seven

5)

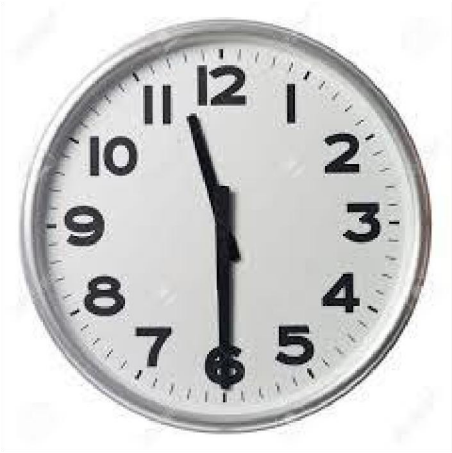

Answer: - 11:30 or half past 11

IV. Draw the clock and show the given time.

1)

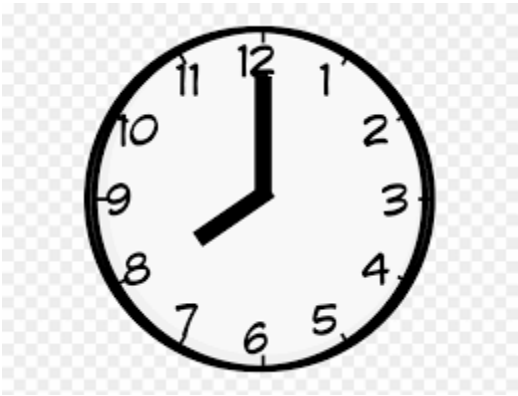

8: 00 or 8 o'clock

2)

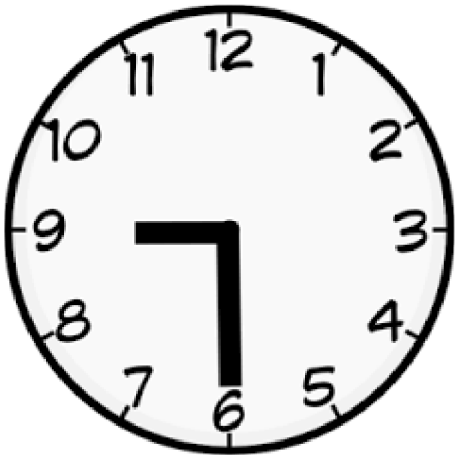

8:30 or half past 8

3)

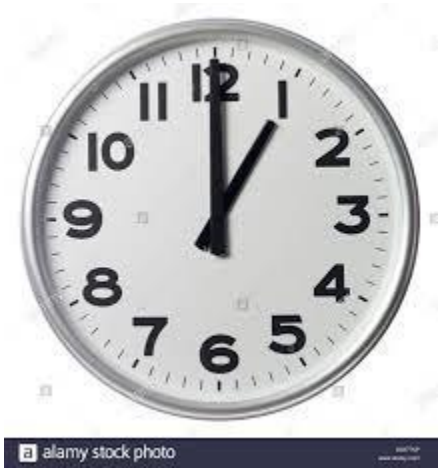

<u>1: 00 or 1 o'clock</u>

4)

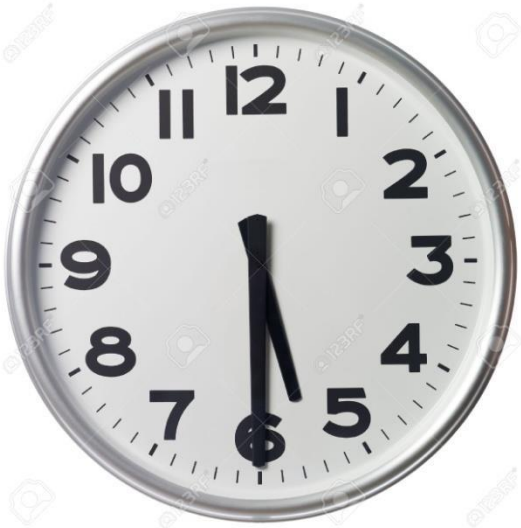

<u>5:30 or half past 5</u>

Ms. Donna Kanikam.