ST. LAWRENCE HIGH SCHOOL

A JESUIT CHRISTIAN MINORITY INSTITUTION

27, BALLYGUNGE CIRCULAR ROAD, KOLKATA- 700019

CLASS – III TERM – 2ND ARITHMETIC WORKSHEET – 25 DATE – 20.06.2020

TIME

I. Fill in the blanks.

1) There are _____ seconds in a minute.

2) There are _____ minutes in an hour.

3) There are _____ hours on the clock.

II. Write the time shown in the figures below.

1)

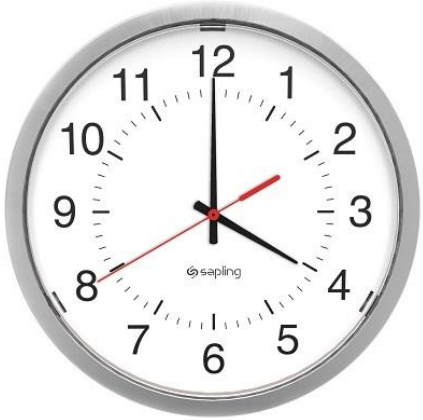

_____

2)

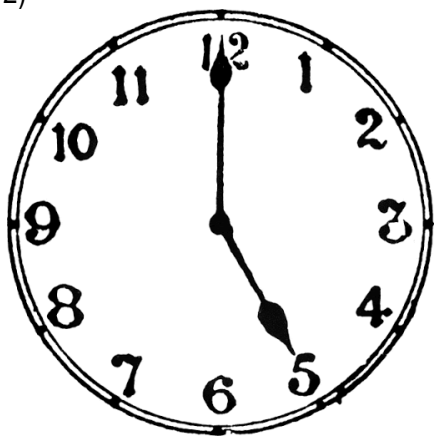

_____

3)

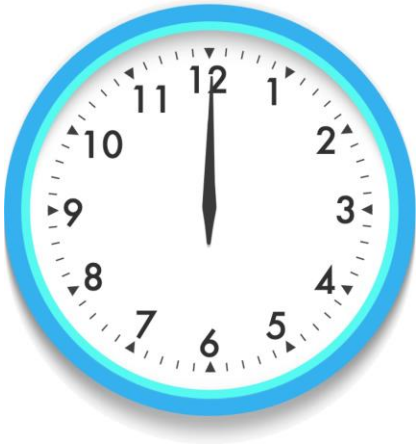

4)

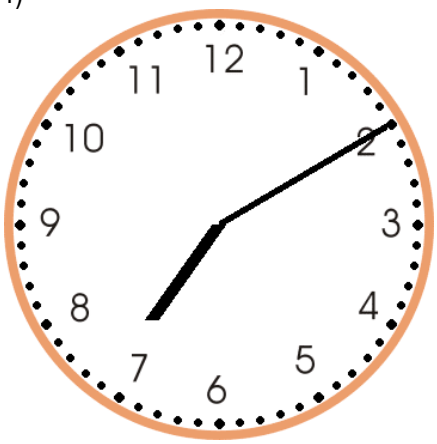

5)

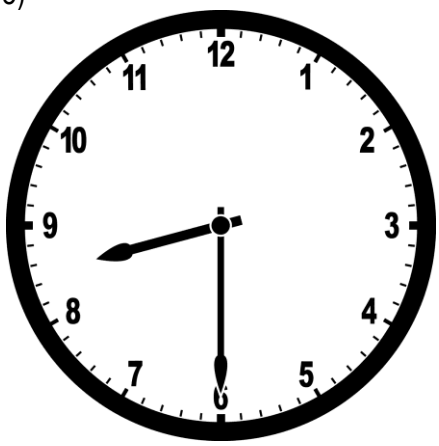

6)

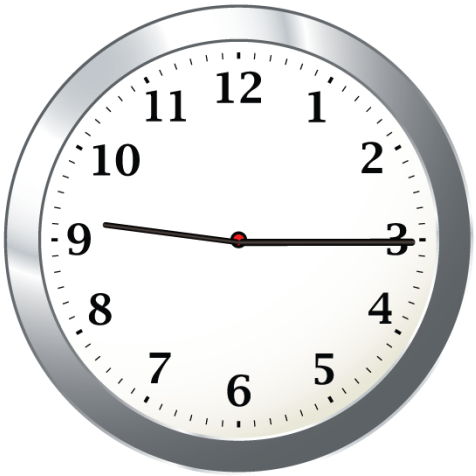

7)

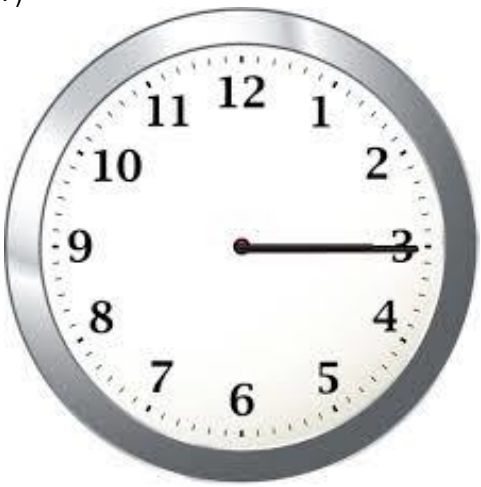

8)

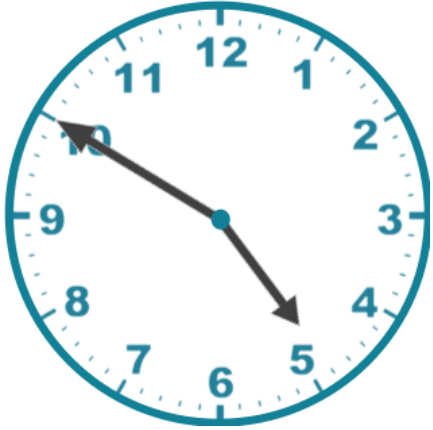

9)

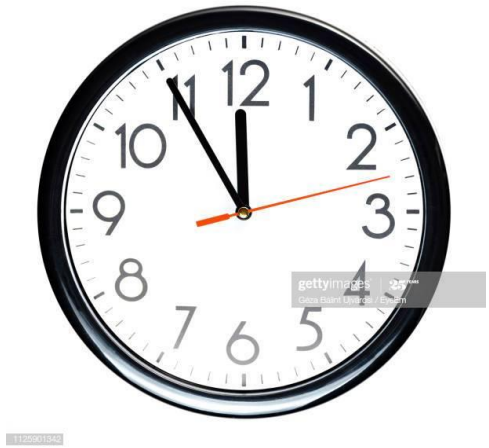

10)

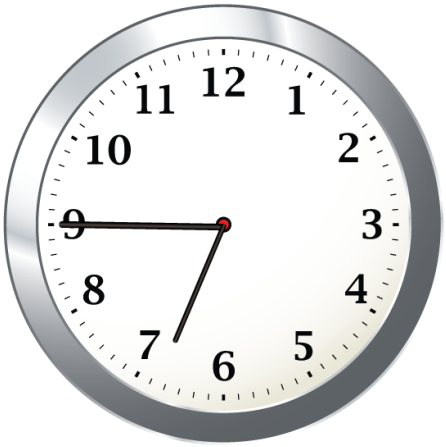

III. Draw the hands on the clocks to indicate the time given below each clock.

1)

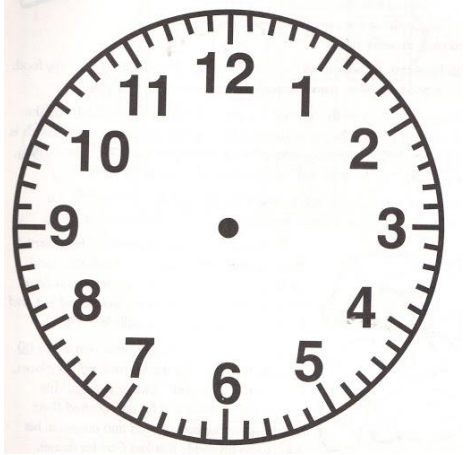

<u>TIME: - 8: 55</u>

2)

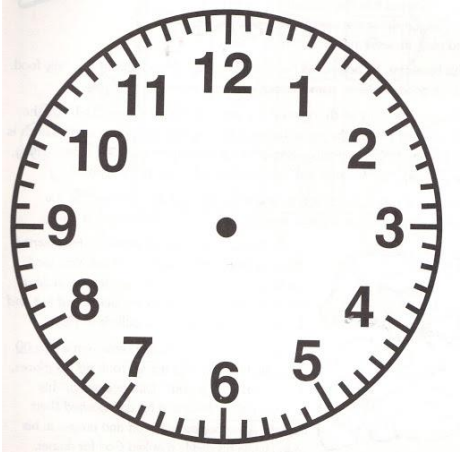

TIME: - 6: 30

3)

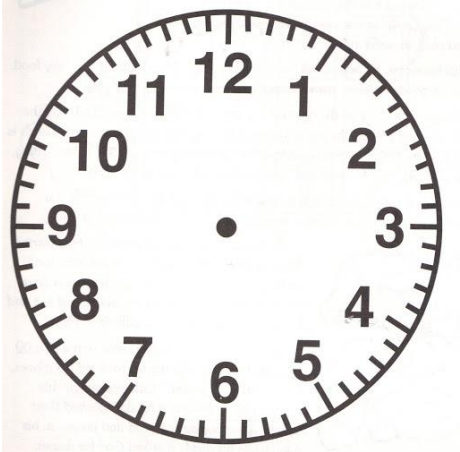

TIME: - 7: 25

4)

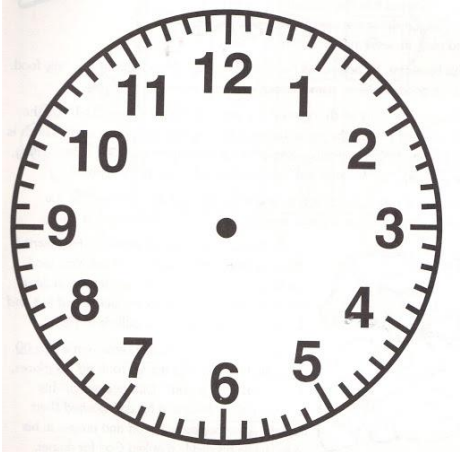

TIME: - 9: 20

5)

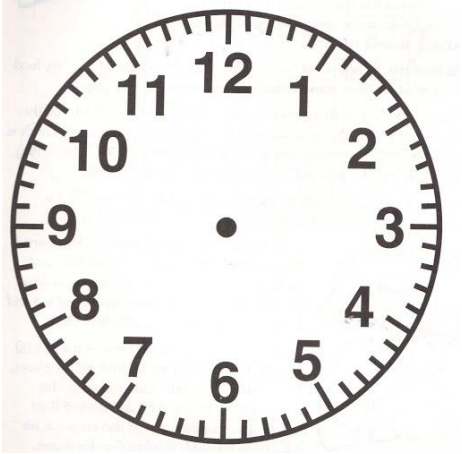

TIME: - 5: 15

6)

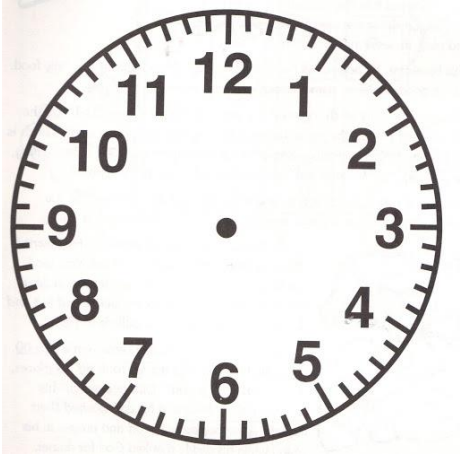

TIME: - 3: 20

7)

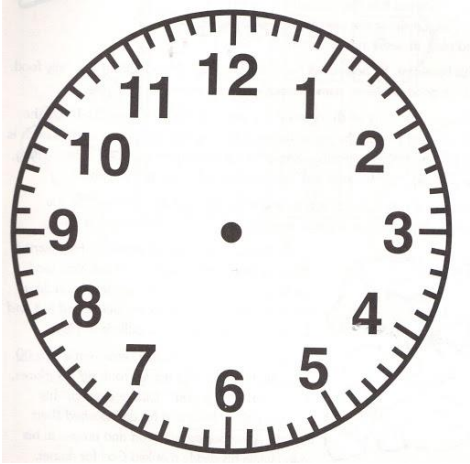

TIME: - 8: 10