ST. LAWRENCE HIGH SCHOOL

A JESUIT CHRISTIAN MINORITY INSTITUTION

Sub: Algebra and Geometry **Class: 7** **Date: 28.06.21**

Duration: 40 min **Worksheet Solution- 31** **Full Marks: 15**

ROTATION

Choose the Correct options:

Q.1) The order of the rotational symmetry of the parallelogram about the centre is

a) 3
b) 1
c) 0

Q.2)

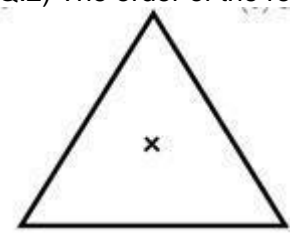

The order of the rotational symmetry of the below figure about the point marked 'x'

a) 3
b) 0
c) 1

Q.3)

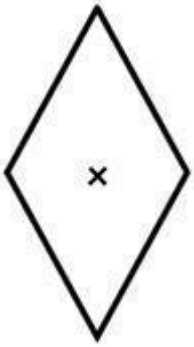

The order of the rotational symmetry of the below figure about the point marked 'x'

a) 0
b) 2
c) 1

Q.4)

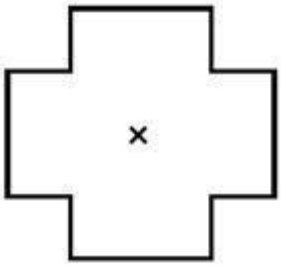

The order of the rotational symmetry of the below figure about the point marked 'x'

a) 3
b) 2

Nilanjana Bhadra

c) 1

Q.5)

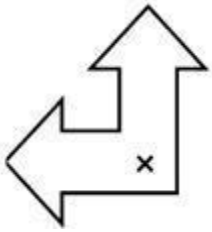

The order of the rotational symmetry of the below figure about the point marked ‘x’

a) 3
b) 0
c) 2

Q.6)

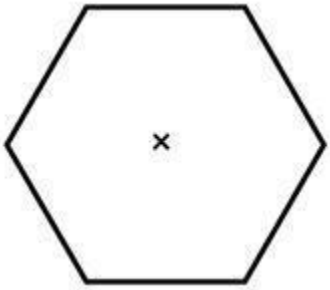

The order of the rotational symmetry of the below figure about the point marked ‘x’

a) 2
b) 3
c) 1

Q.7)

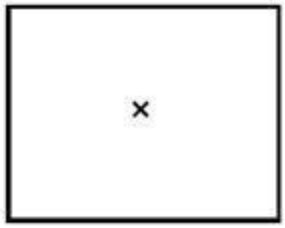

The order of the rotational symmetry of the below figure about the point marked ‘x’

a) 2
b) 3
c) 0

Q.8)

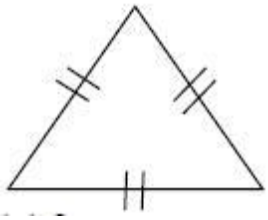

State the order of rotational symmetry

a) 3
b) 4
c) 5

Q. 9)

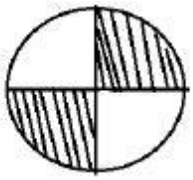

State the order of rotational symmetry

a) 1
b) 2
c) 3

Q. 10)

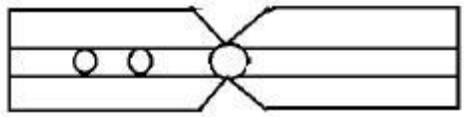

State the order of rotational symmetry

a) 1
b) 2
c) 3

Q.11)

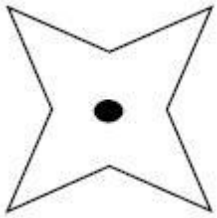

State the order of rotational symmetry

a) 3
b) 4
c) 5

Q.12)

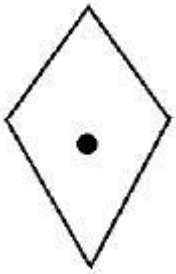

State the order of rotational symmetry

a) 1
b) 2
c) 3

Q.17)

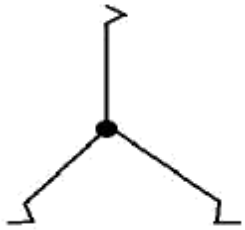

State the order of rotational symmetry

a) 1
b) 2
c) 3

Q.14)

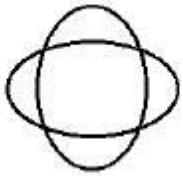

State the order of rotational symmetry

a) 5
b) 4
c) 3

Q.15) Which of the following does not have an order 4 of rotational symmetry?

(a)

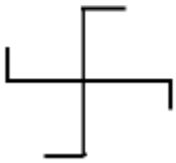

(b)

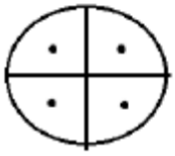

(c)

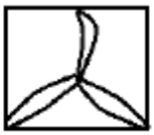