ST. LAWRENCE HIGH SCHOOL

A JESUIT CHRISTIAN MINORITY INSTITUTION

Sub: Algebra and Geometry **Class: 7** **Date: 10.07.21**

Duration: 40 min **Worksheet 34** **Full Marks: 15**

GRAPHS

Choose the Correct options:

1. A set of two real numbers that locate a point on a plane is called _____.

   (a) Origin
   (b) Coordinate Plane
   (c) Ordered Pair
   (d) Graph

2. The __ - axis is vertical in the coordinate plane.

   (a) X
   (b) Y
   (c) Z
   (d) None of the above

3. Which letter represents the first number in an ordered pair?

   (a) X
   (b) Y
   (c) T
   (d) G

4.

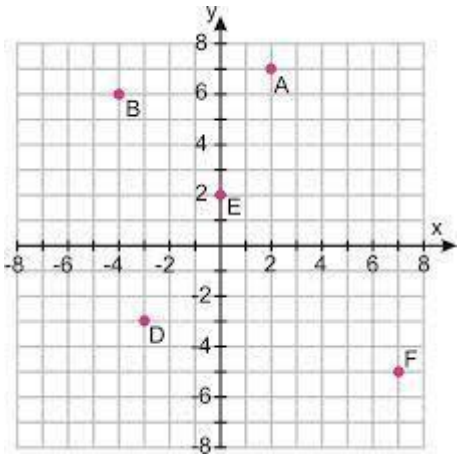

Where is point A located?

   (a) (7,2)
   (b) (2,6)
   (c) (-2,7)
   (d) (2,7)

5. In what order to you follow ordered pairs?

   (a) vertex first then y
   (b) y first then x
   (c) none of these
   (d) x first then y

Nilanjana Bhadra

6.

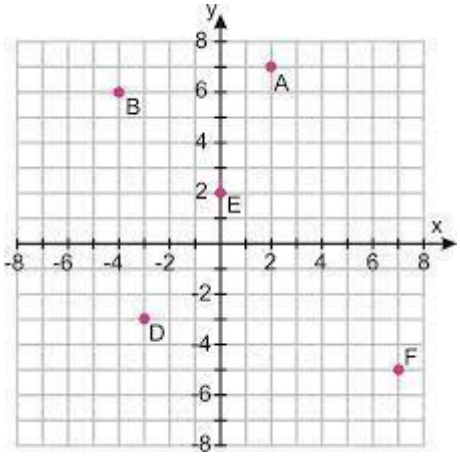

Where is point E located?

(a) (2,0)
(b) (2,2)
(c) (0,2)
(d) (0,0)

7. Which number represents the second number in an ordered pair?

(a) X
(b) Y
(c) T
(d) G

8.

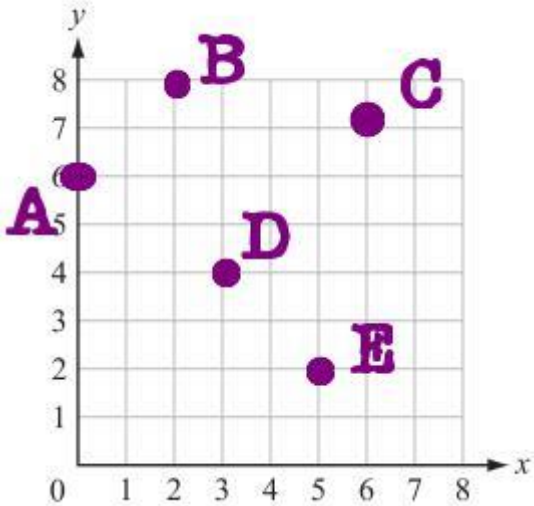

What is the ordered pair of point E?

(a) (2,5)
(b) (5,2)
(c) (-5,2)
(d) (5,-2)

9. Name the quadrant that the point lies in.(3, -4)

(a) Quadrant 1
(b) Quadrant 2
(c) Quadrant 3
(d) Quadrant 4

10.

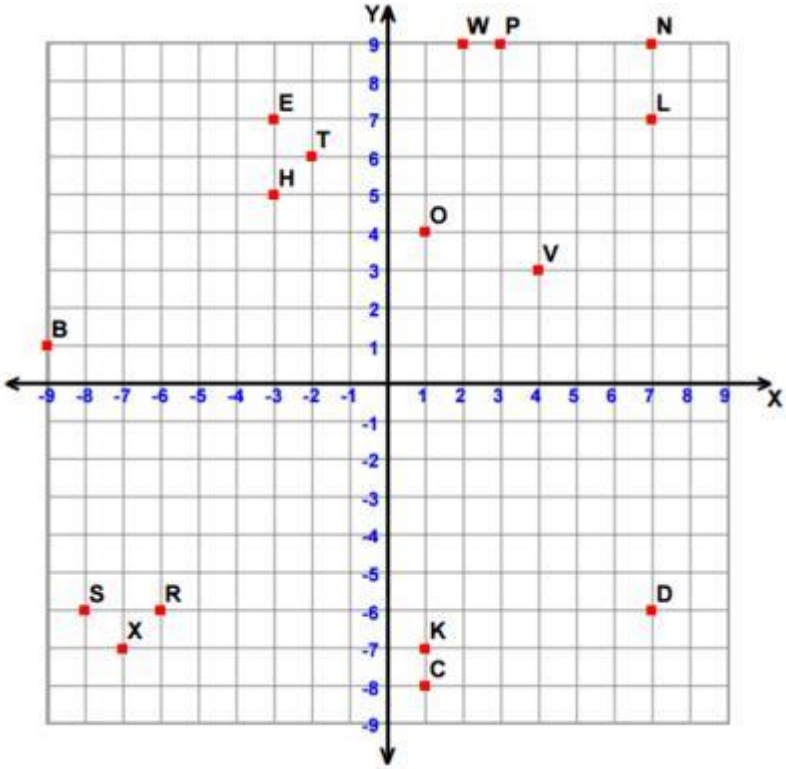

In which quadrant is Point C located?

(a) Quadrant 1
(b) Quadrant 2
(c) Quadrant 3
(d) Quadrant 4

11. In the ordered pair (4,9), which number is the y-coordinate?

(a) 4
(b) 9
(c) neither
(d) both

12. How do you write an ordered pair?

(a) (X,X)
(b) (Y,X)
(c) (X,Y)
(d) (Y,Y)

13. Name the quadrant that the point lies in. (-3, 8)

(a) Quadrant 1
(b) Quadrant 2
(c) Quadrant 3
(d) Quadrant 4

14.

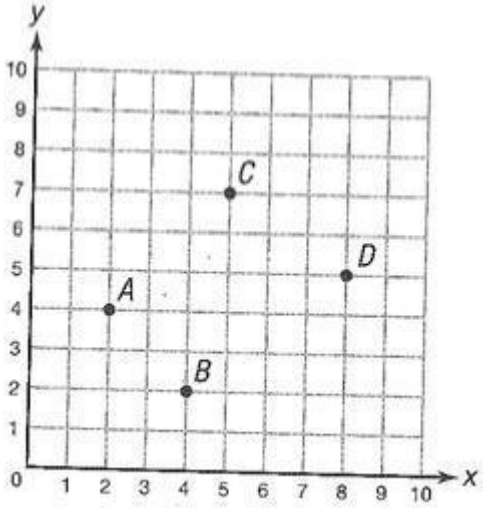

What letter is located at (8, 5)?

(a) A
(b) B
(c) C
(d) D

15. If the x-coordinate and y-coordinate are both negative numbers. What quadrant will the point lie in?

(a) Quadrant 1
(b) Quadrant 2
(c) Quadrant 3
(d) Quadrant 4