ST. LAWRENCE HIGH SCHOOL
A JESUIT CHRISTIAN MINORITY INSTITUTION
27, BALLYGUNGE CIRCULAR ROAD, KOLKATA- 700019

CLASS – III **ARITHMETIC WORKSHEET – 9** **DATE – 16.04.2020**

SHAPES

I.

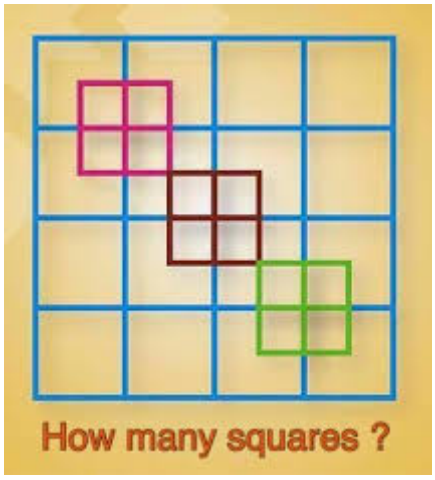

Count the number of squares in the given figure.

Answer: 40

II.

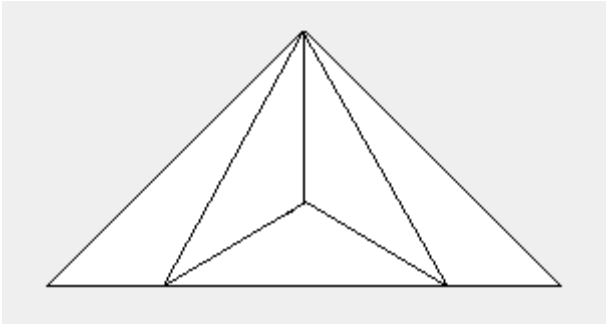

Count the number of triangle in the given figure.

Answer: 6

III. Who am I?

1) **I have one flat circular face, one curved face, one curved edge and one vertex. I am cone.**

2) **I have six square flat faces, twelve straight edges and eight vertices. I am cube.**

3) **I have one curved surface, no edge or vertex. I am sphere.**

4) **I have six rectangular flat faces, twelve straight edges and eight vertices. I am cuboid.**

5) **I have two flat circular faces, one curved face, two curved edges and no vertex. I am cylinder.**

IV. Match the following objects with their corresponding shapes.
Write the names of the shapes below the image of the shapes.

1)

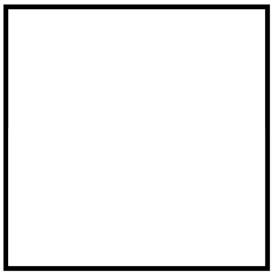

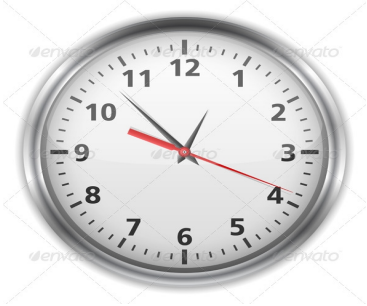

3

2)

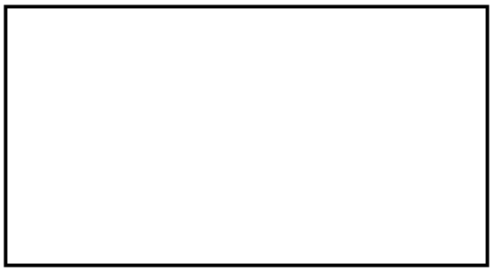

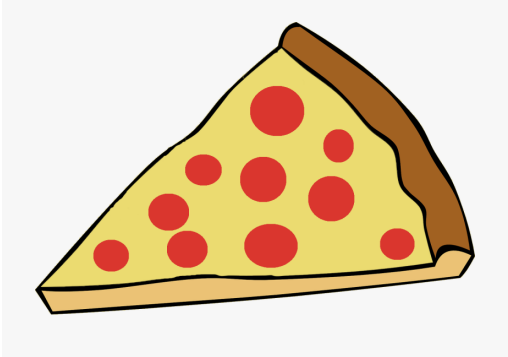

4

3)

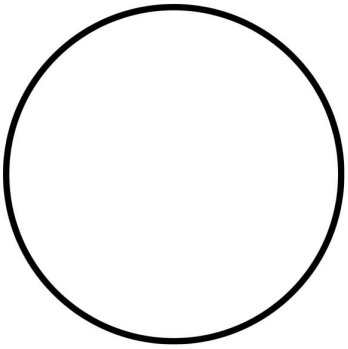

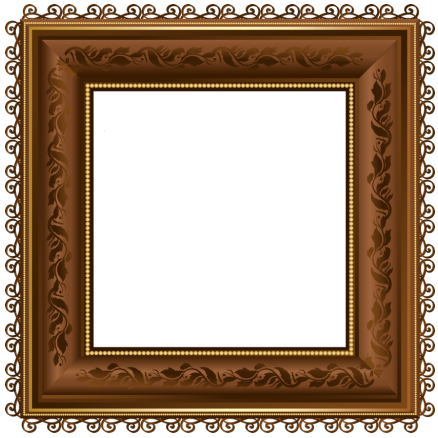

1

4)

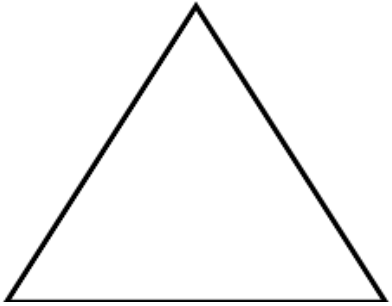

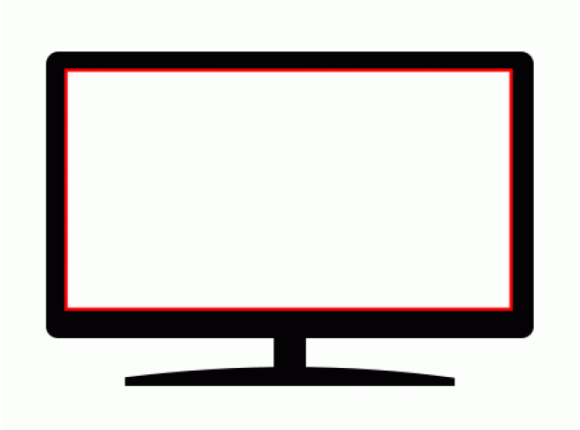

2

5)

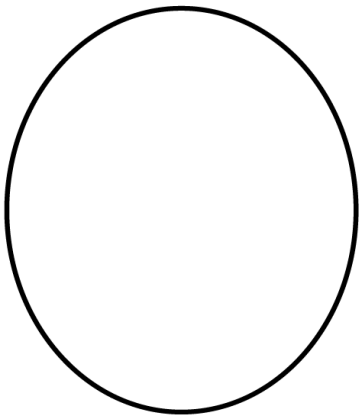

6)

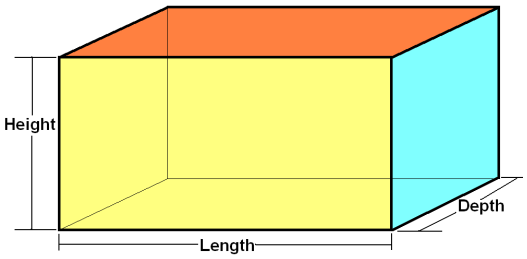
Height
Depth
Length

7)

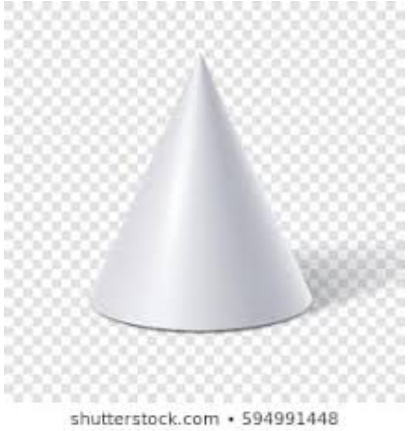
shutterstock.com • 594991448

8)

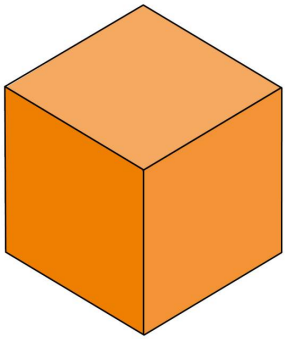

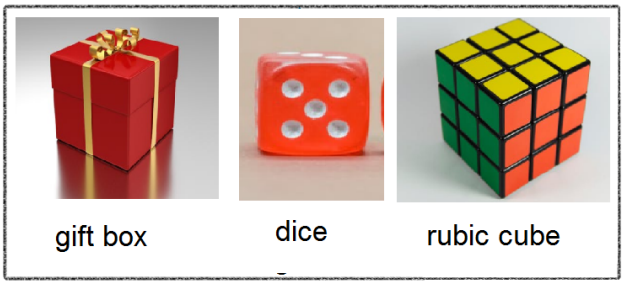
gift box
dice
rubic cube

8

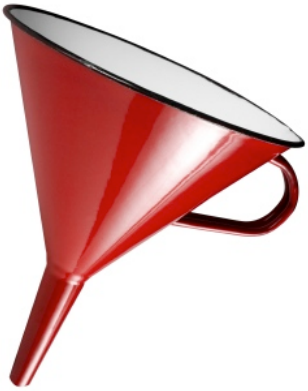

7

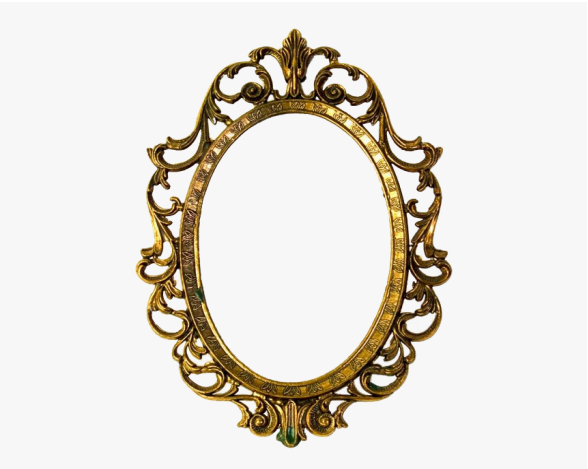

5

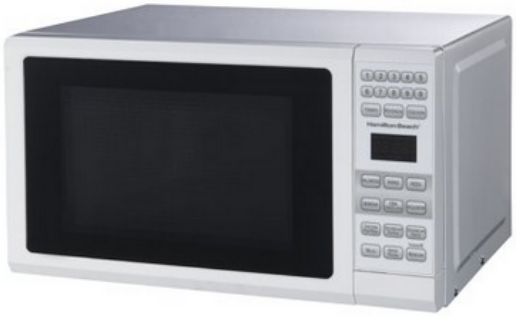

6

9)

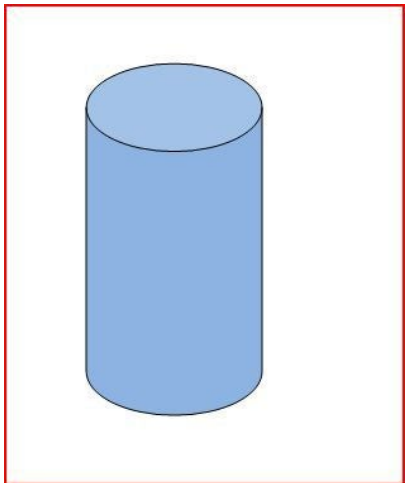

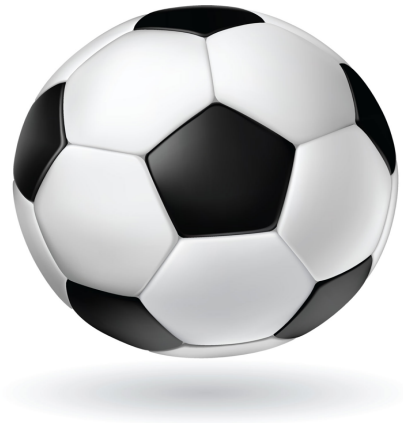

10

10)

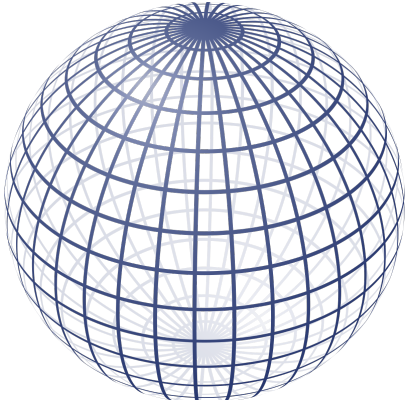

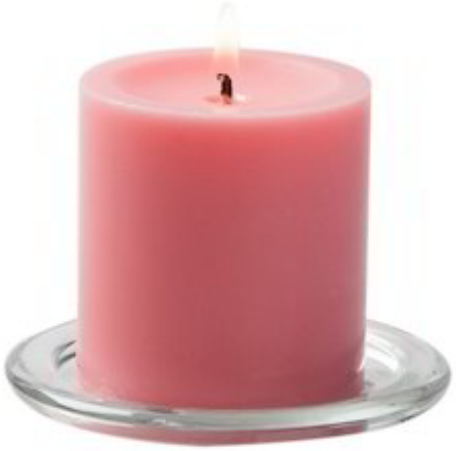

9

V. Name the following shapes and colour the flat faces with blue and curved faces with yellow colour and show the vertices with red colour.(Children will colour on their own.)

1)

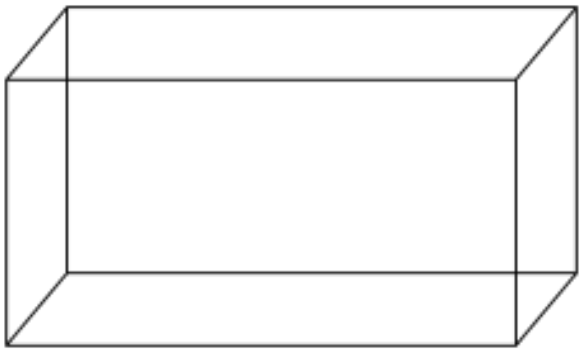

Answer: CUBOID

---

2)

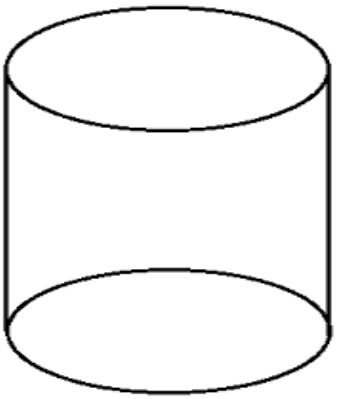

Answer: CYLINDER

---

3)

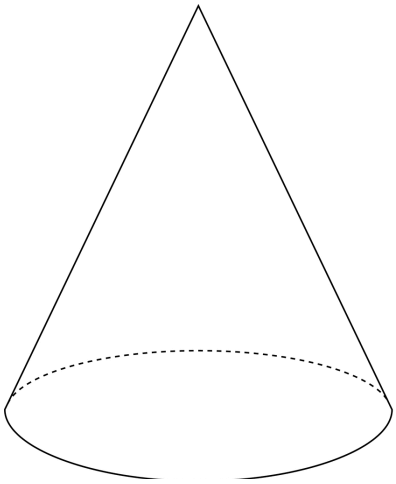

Answer: CONE

Monjita Biswas